Can you tell the time?

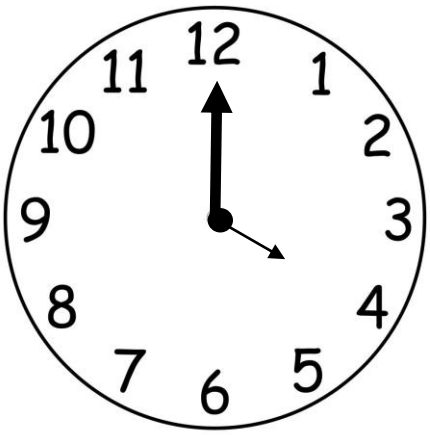

O'clock

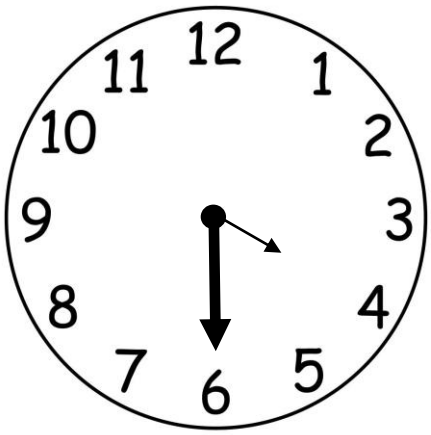

Half past

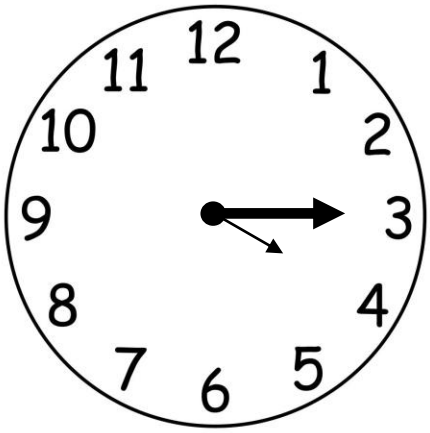

Quarter to

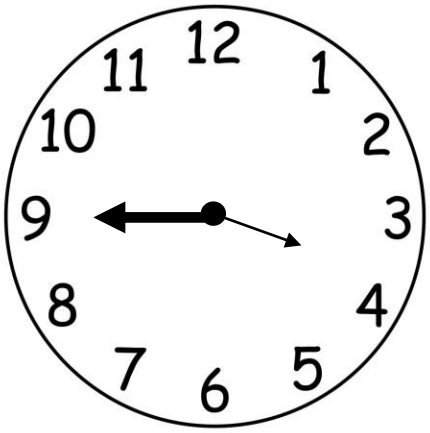

Quarter past

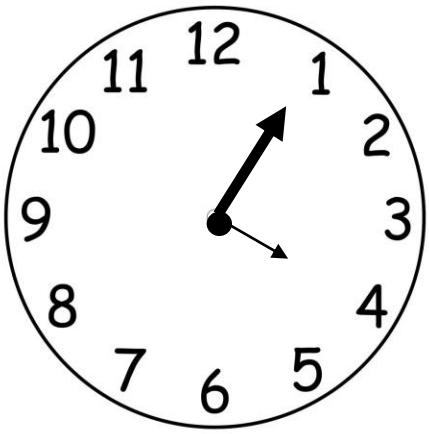

5 past

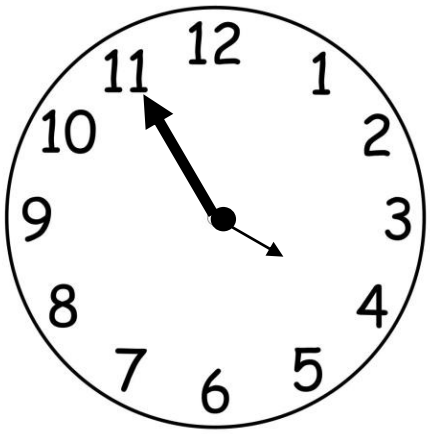

5 to